E.M.E.F "PROFESSORA CLARINDA DE ALMEIDA MELLO"

1º ANO C PROFESSORA: ANA CLEIDE

SEMANA DE 29/06 À 03/07 ANO:2020

OBSERVE AS COLEÇÕES E REGISTRE A QUANTIDADE:

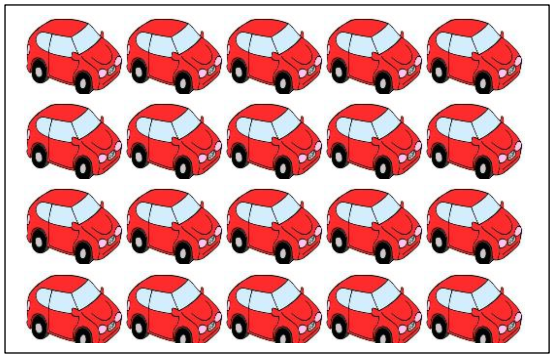

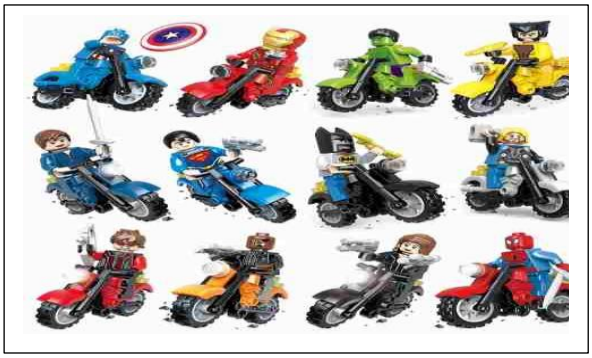

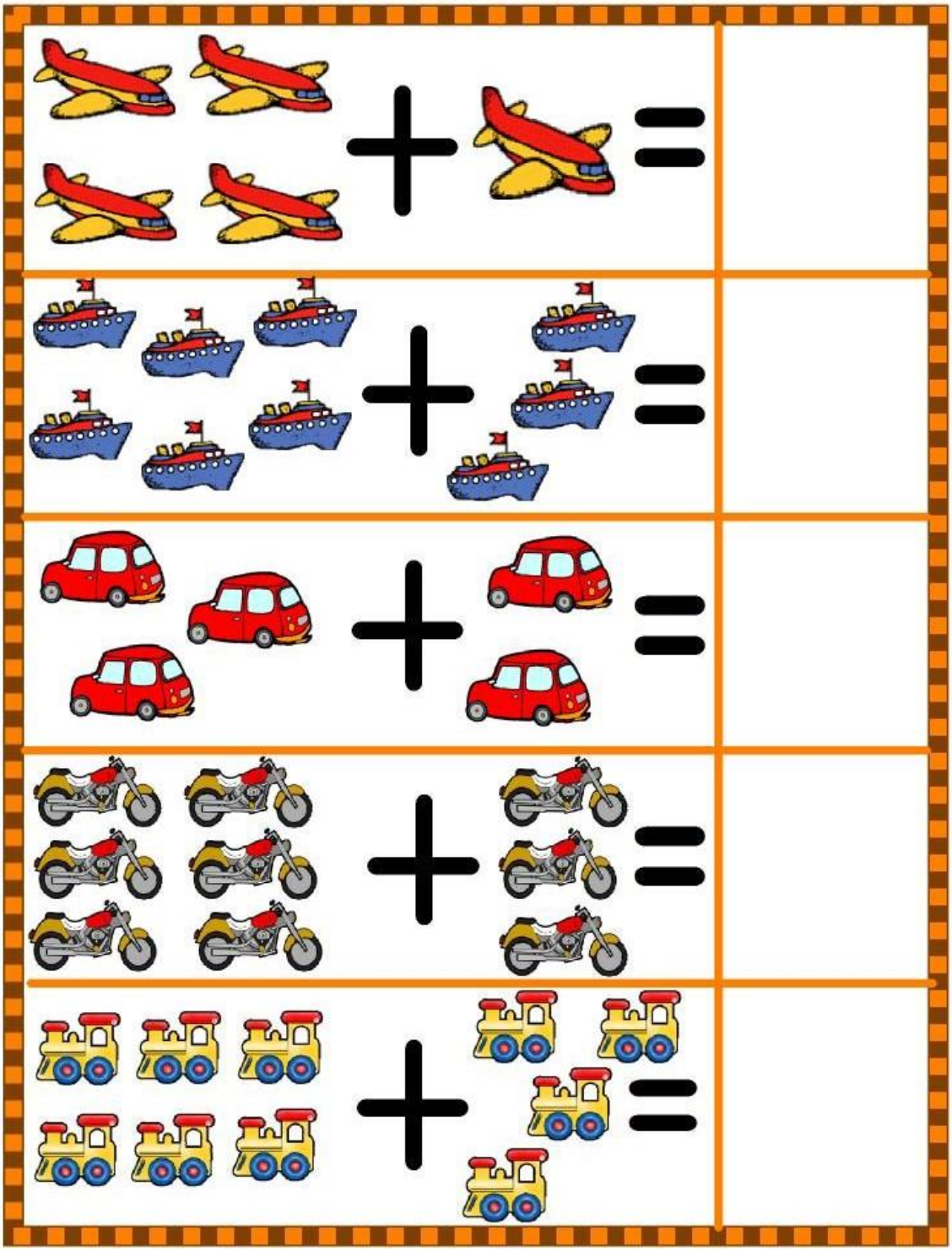

PINTE O NÚMERO MAIOR DE CADA DUPLA :

35	53
28	43
42	24
11	22
62	29
60	59
57	36
21	11
19	20
41	14
50	69
39	477

https://2.bp.blogspot.com/-g0yEGA3vIfY/UVtfwTpXQfI/AAAAAAAAXS0/G6Ici76TJ30/s1600/sumas4.jpg